Name: _____ Date: _____

Draw the Clock

Draw the hour hand and minute hand for each clock.

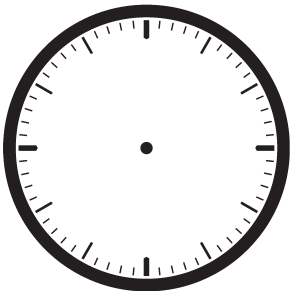

12:15

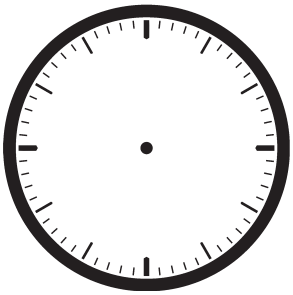

3:30

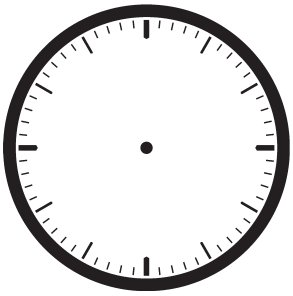

4:45

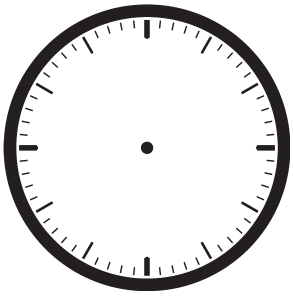

8:30

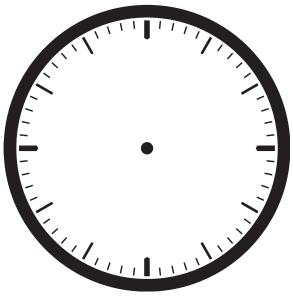

10:15

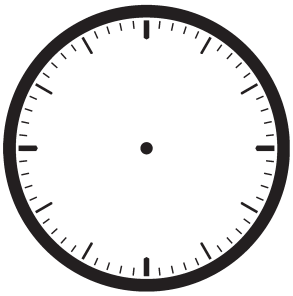

11:45

Name: _____ Date: _____

Draw the Clock

Draw the hands for each clock.

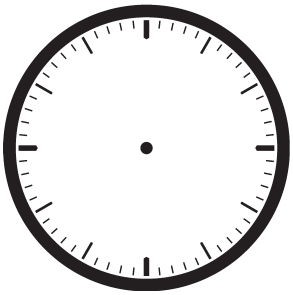

1:15

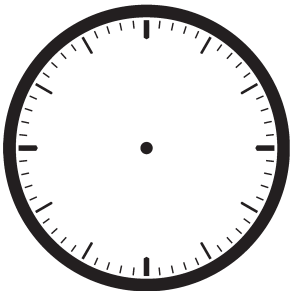

2:30

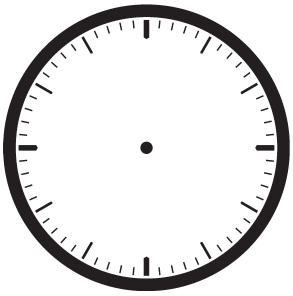

3:45

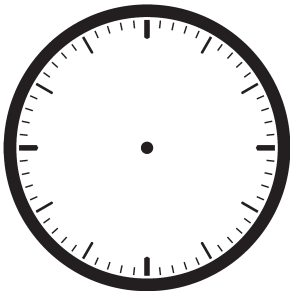

4:00

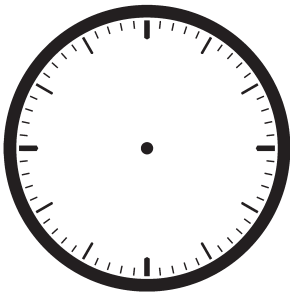

6:15

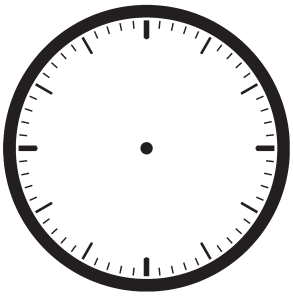

8:45